Übungen zum Satz des Pythagoras

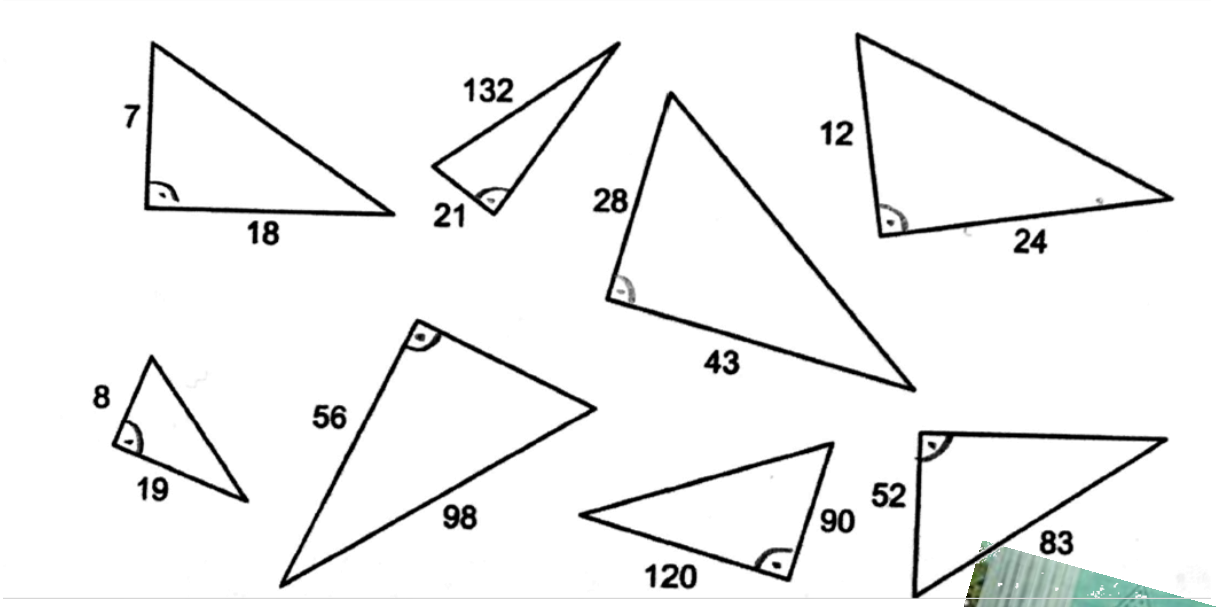

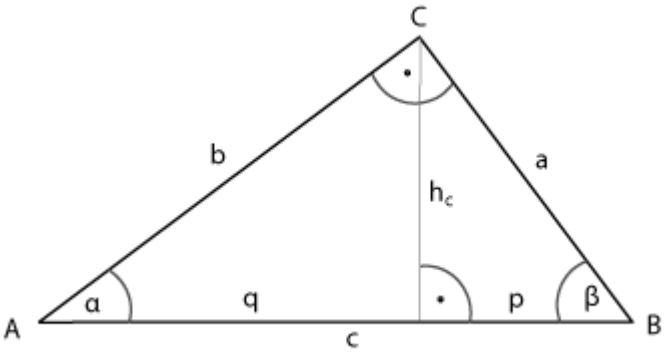

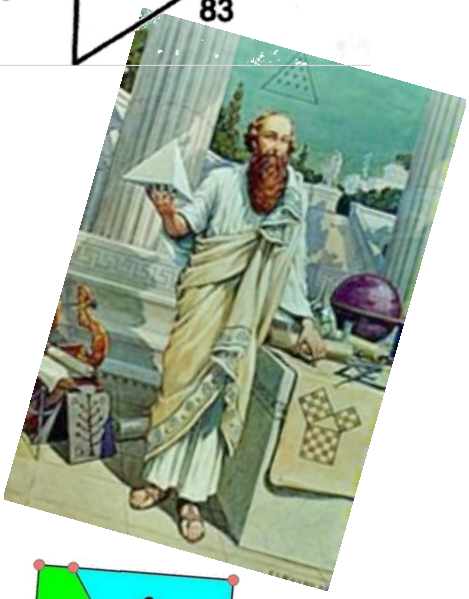

Berechne jeweils die fehlende Seite des Dreiecks

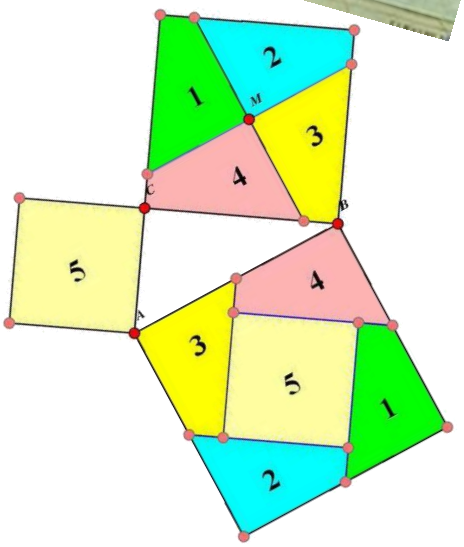

Bildquelle: https://freimaurer-wiki.de/index.php/Pythagoras

Berechne die gesuchten Strecken (in cm):

a) a = 8 b= 7 c = ?
b) b=11 h=4 q = ?
c) a = 17 p = 8,5 h = ?
d) b = 8,5 q = 6,8 p = 3,2 a=? h=?